Subtract Up To 20 - Subtract 8

Name _____ Date _____

Complete the subtraction sentence

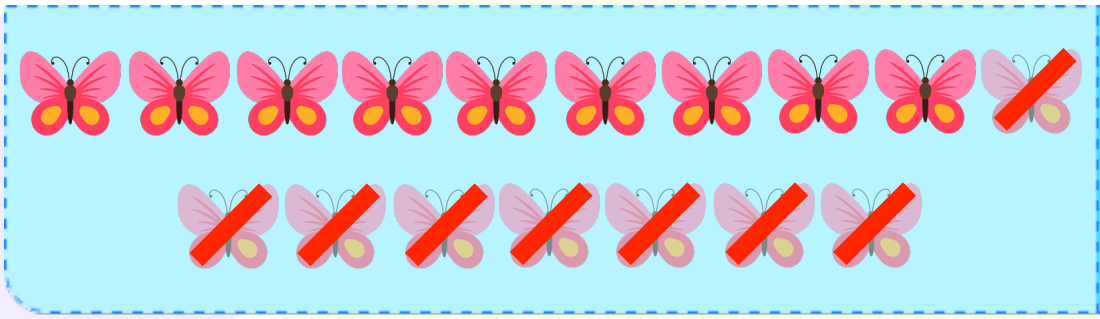

Hint: Count the number of butterflies that have not been struck.

17 - 8 = ___

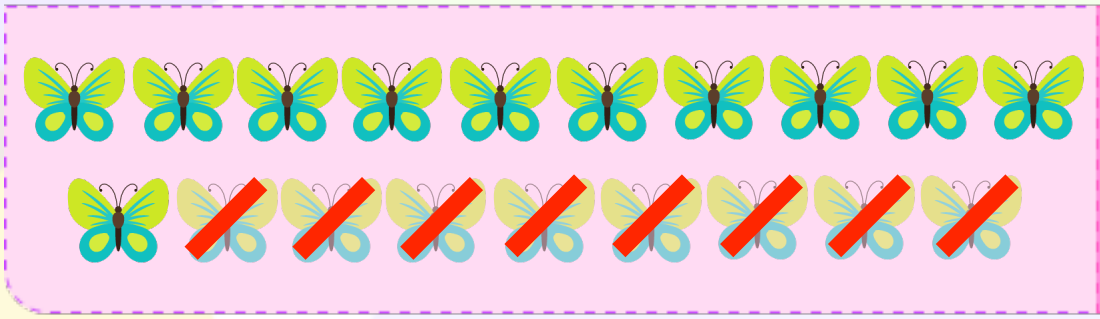

19 - 8 = ___

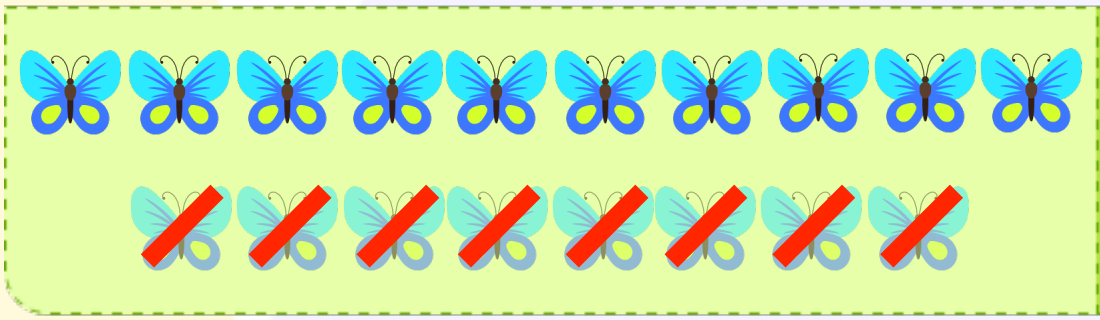

18 - 8 = ___

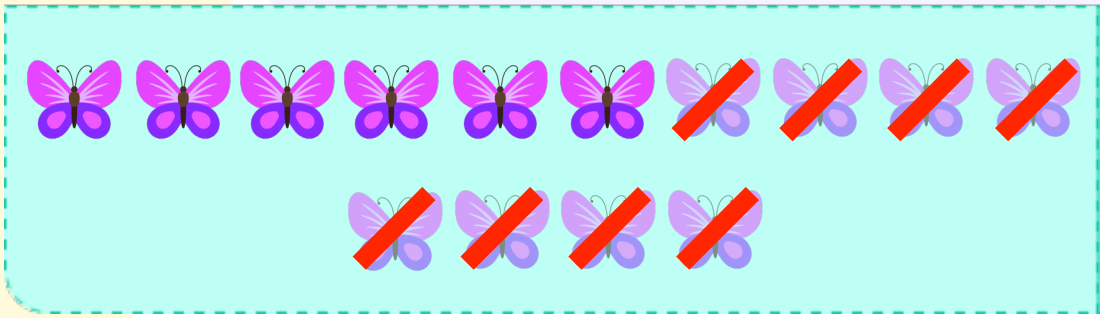

14 - 8 = ___

Download the Curriculum-based **INFIQ** Digital Workbook from the App Store for **UNLIMITED QUESTIONS**

www.infiq.education

INFINITE QUIZZES