MATH WORKBOOK

INFIQ
Infinite Quizzes

Because Math Needs Practice

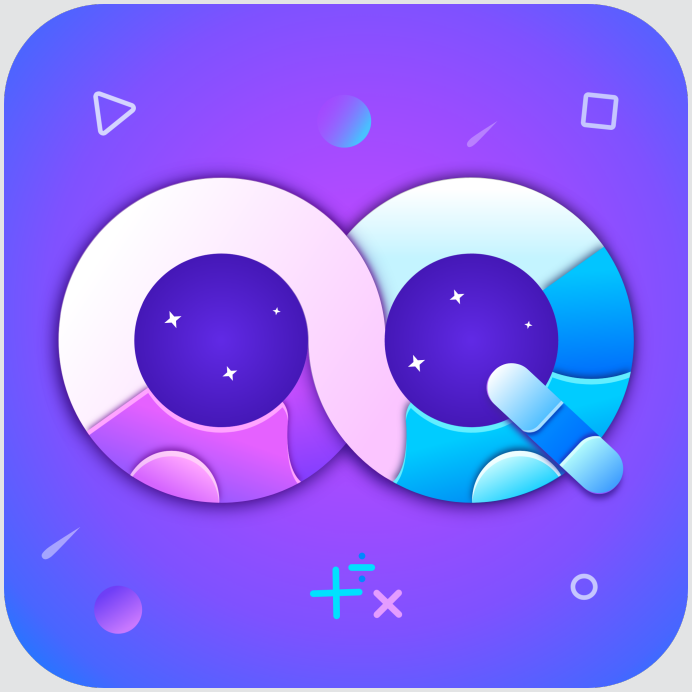

Also available,
Comprehensive
Digital Math Workbook
For Grades 1-5

Visit www.infiq.education for curriculum-based worksheets

Grade 01

Counting & Number Patterns

Skip Counting by Twos – using models

Counting & Number Patterns - Skip Count By 2s

Name _____ Date _____

Count by 2s and write how many flowers are there in all?

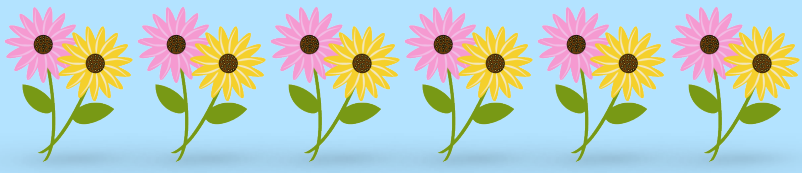

Flowers

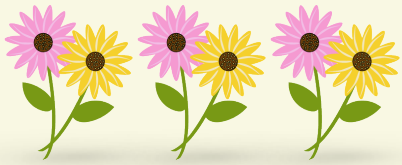

Flowers

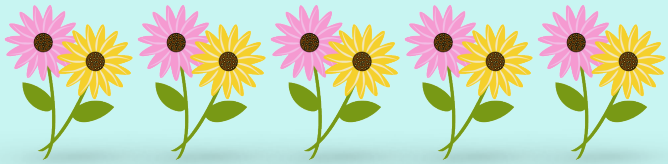

Flowers

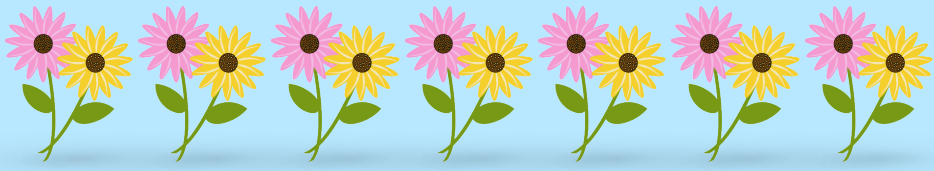

Flowers

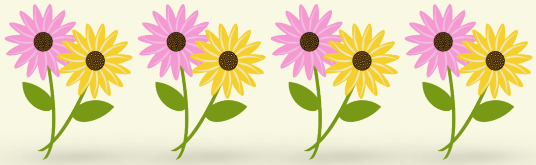

Flowers

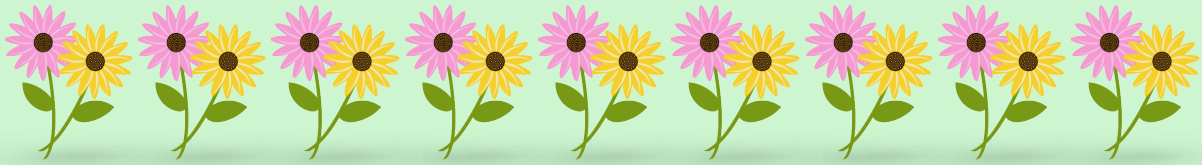

Flowers

Download the Curriculum-based **INFIQ** Digital Workbook from the App Store for **UNLIMITED QUESTIONS**

www.infiq.education

INFINITE QUIZZES

Counting & Number Patterns - Skip Count By 2s

Name _____ Date _____

Count by 2s and write how many cherries are there in all?

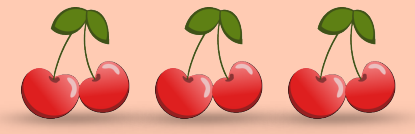

Cherries

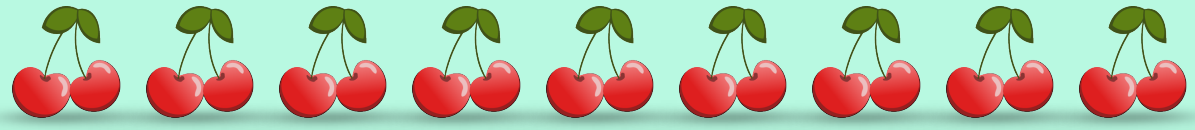

Cherries

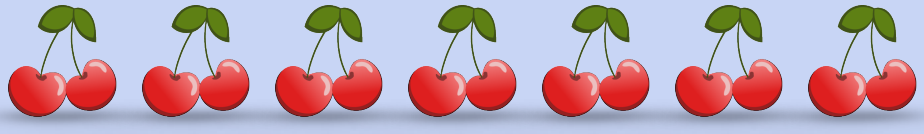

Cherries

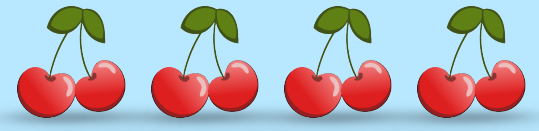

Cherries

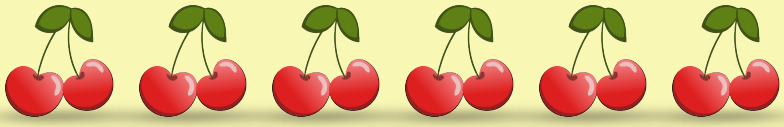

Cherries

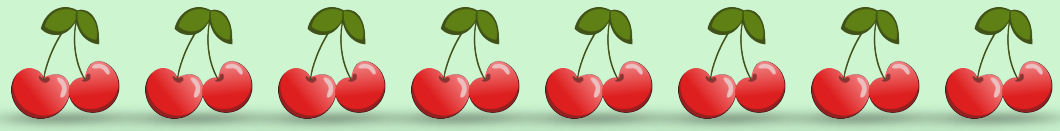

Cherries

Download the Curriculum-based **INFIQ** Digital Workbook from the App Store for **UNLIMITED QUESTIONS**

www.infiq.education

INFINITE QUIZZES

Counting & Number Patterns - Skip Count By 2s

Name _____ Date _____

Count by 2s and write how many candles are there in all?

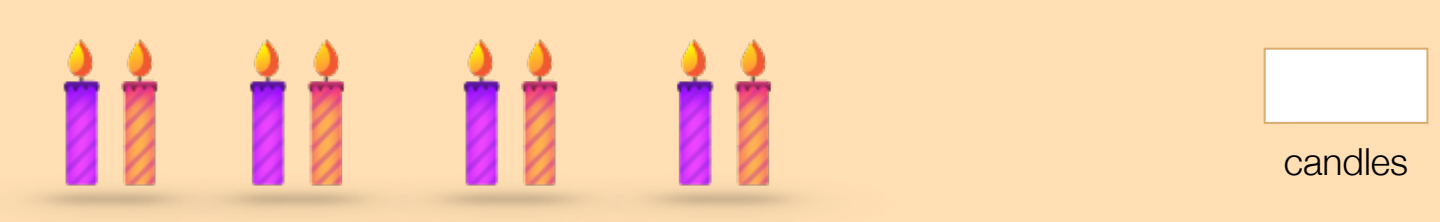

_____ candles

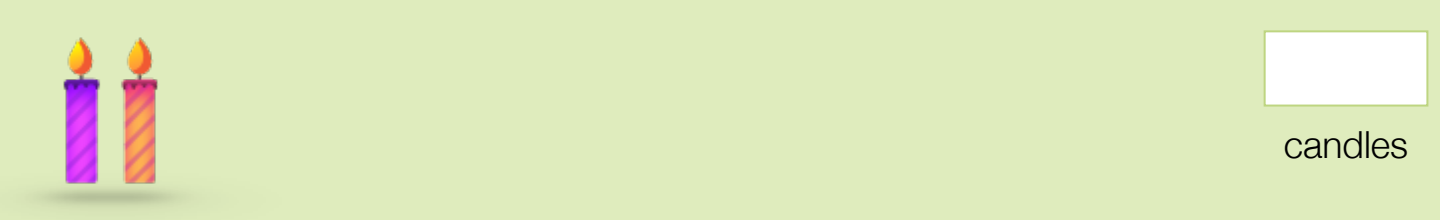

_____ candles

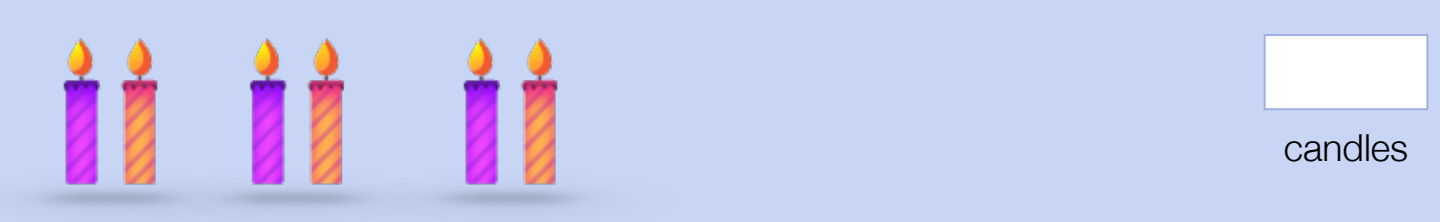

_____ candles

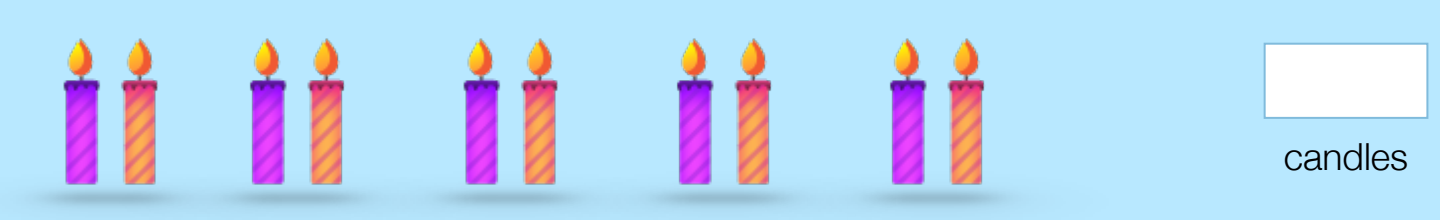

_____ candles

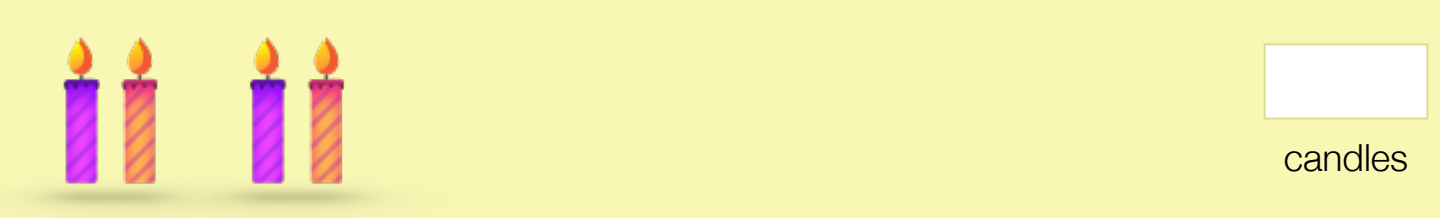

_____ candles

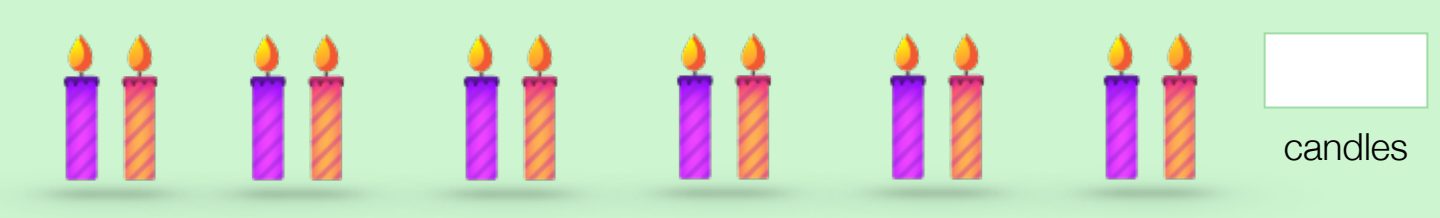

_____ candles

Download the Curriculum-based **INFIQ** Digital Workbook from the App Store for **UNLIMITED QUESTIONS**

www.infiq.education
INFINITE QUIZZES

Counting & Number Patterns - Skip Count By 2s

Name _____ Date _____

Count by 2s and write how many bottles are there in all?

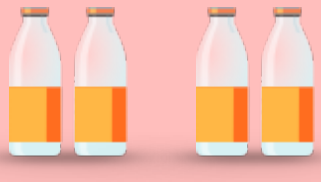

bottles

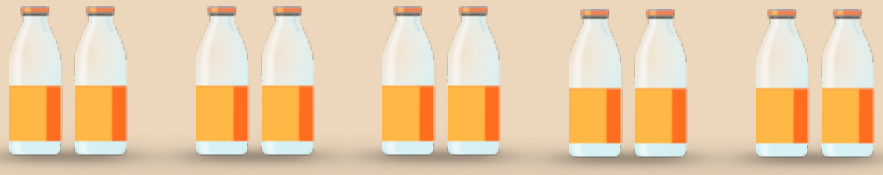

bottles

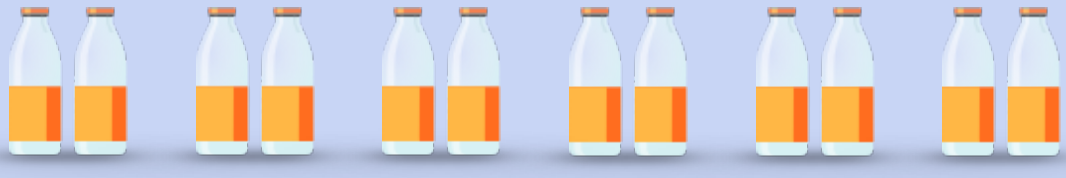

bottles

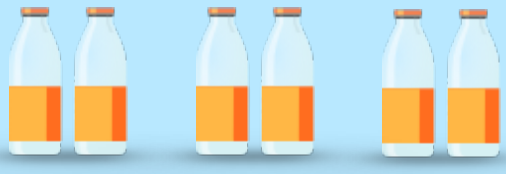

bottles

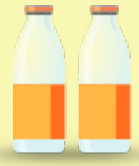

bottles

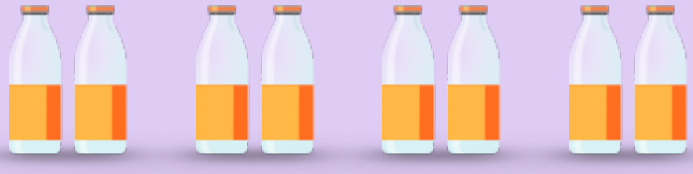

bottles

Download the Curriculum-based **INFIQ** Digital Workbook from the App Store for **UNLIMITED QUESTIONS**

www.infiq.education
INFINITE QUIZZES

Counting & Number Patterns - Skip Count By 2s

Name _____ Date _____

Count by 2s and write how many balloons are there in all?

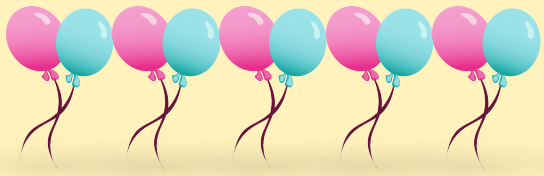

_____ balloons

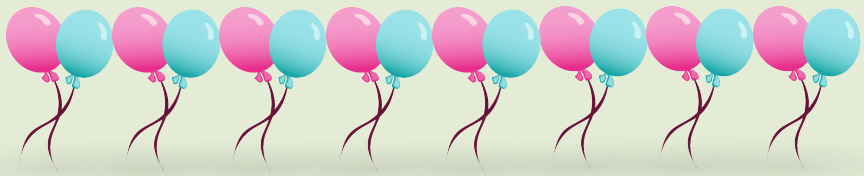

_____ balloons

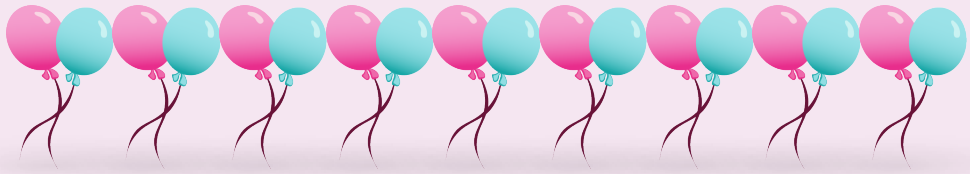

_____ balloons

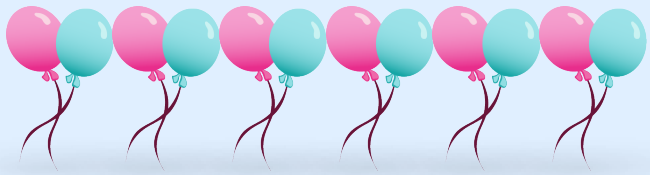

_____ balloons

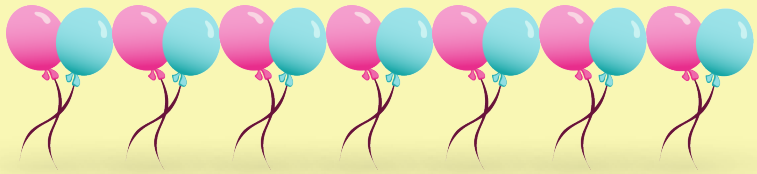

_____ balloons

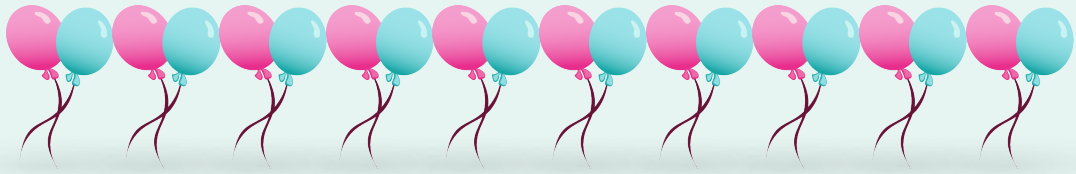

_____ balloons

Download the Curriculum-based **INFIQ** Digital Workbook from the App Store for **UNLIMITED QUESTIONS**

www.infiq.education
INFINITE QUIZZES

Counting & Number Patterns - Skip Count By 2s

Name _____ Date _____

Count by 2s and write how many bananas are there in all?

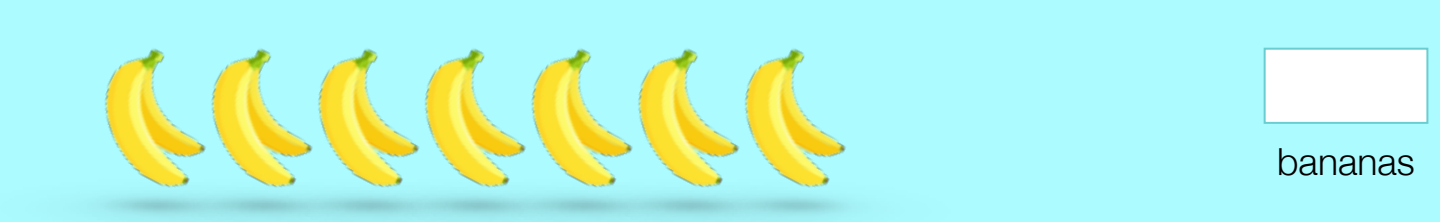

bananas

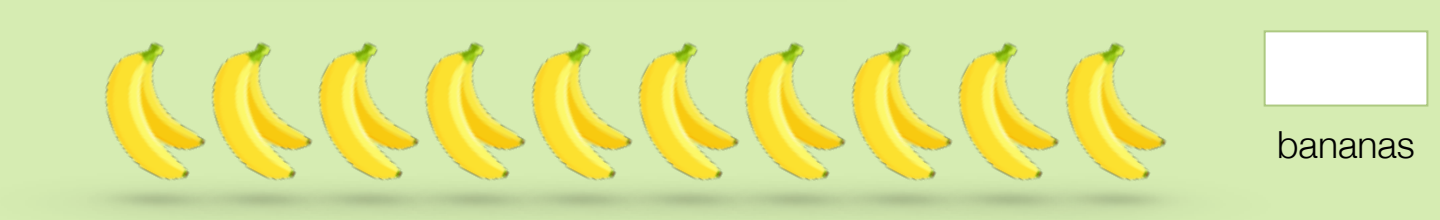

bananas

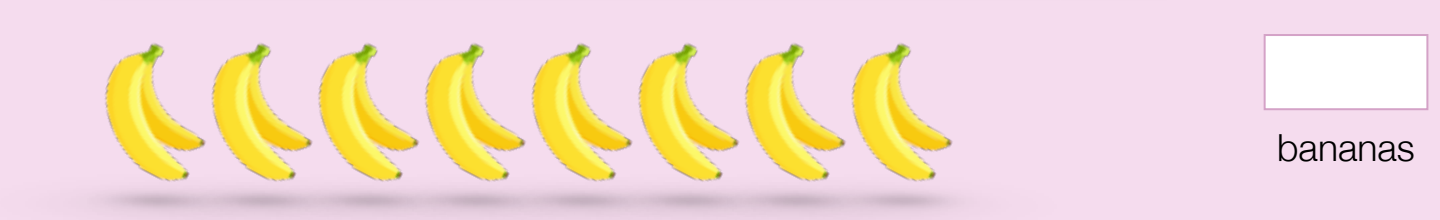

bananas

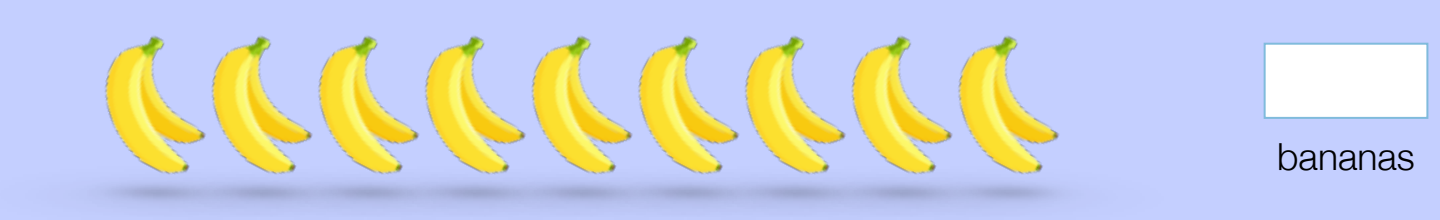

bananas

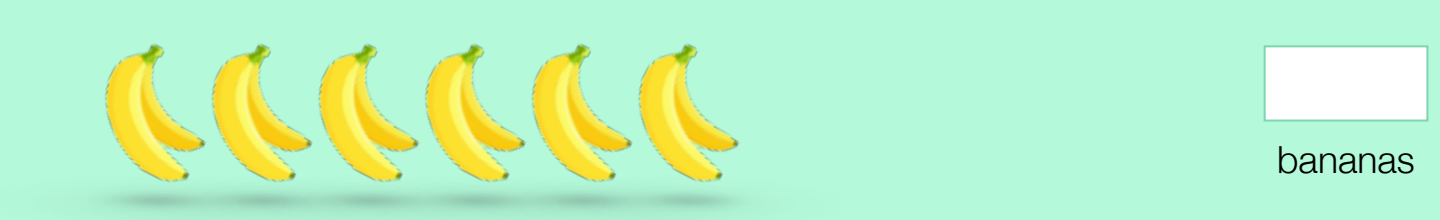

bananas

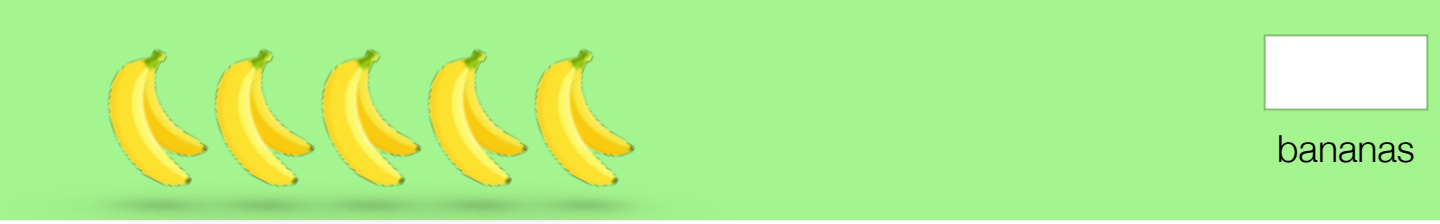

bananas

Download the Curriculum-based **INFIQ** Digital Workbook from the App Store for **UNLIMITED QUESTIONS**

www.infiq.education
INFINITE QUIZZES

Counting & Number Patterns - Skip Count By 2s

Name _____ Date _____

Count by 2s and write how many socks are there in all?

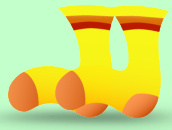

socks

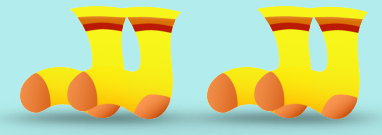

socks

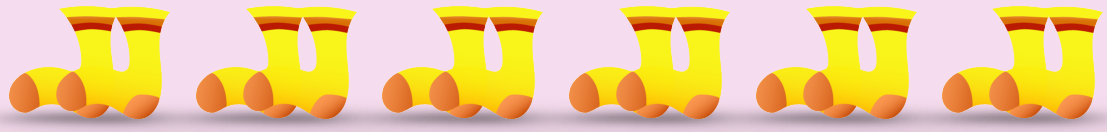

socks

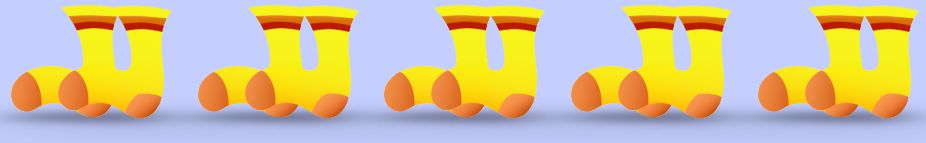

socks

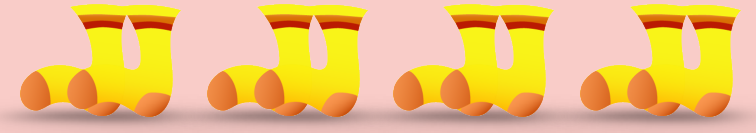

socks

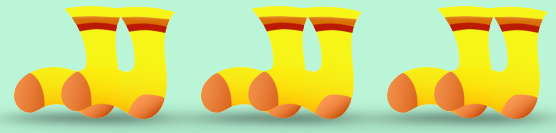

socks

Download the Curriculum-based **INFIQ** Digital Workbook from the App Store for **UNLIMITED QUESTIONS**

www.infiq.education
INFINITE QUIZZES

Counting & Number Patterns - Skip Count By 2s

Name _____ Date _____

Count by 2s and write how many cookies are there in all?

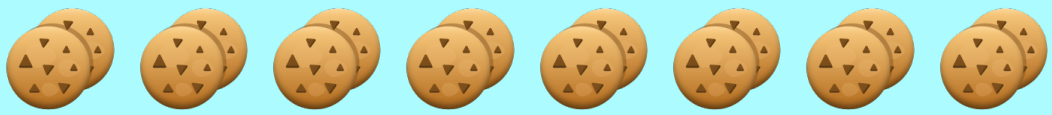

cookies

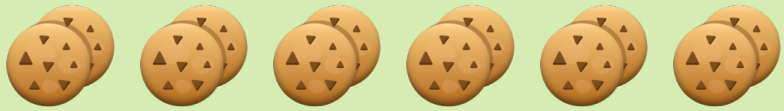

cookies

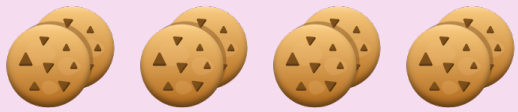

cookies

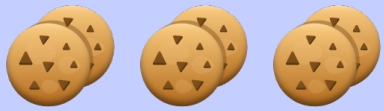

cookies

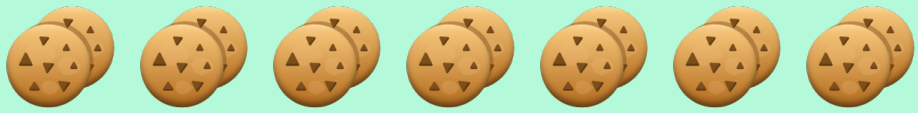

cookies

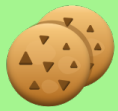

cookies

Download the Curriculum-based **INFIQ** Digital Workbook from the App Store for **UNLIMITED QUESTIONS**

www.infiq.education
INFINITE QUIZZES

Counting & Number Patterns - Skip Count By 2s

Name _____ Date _____

Count by 2s and write how many pencils are there in all?

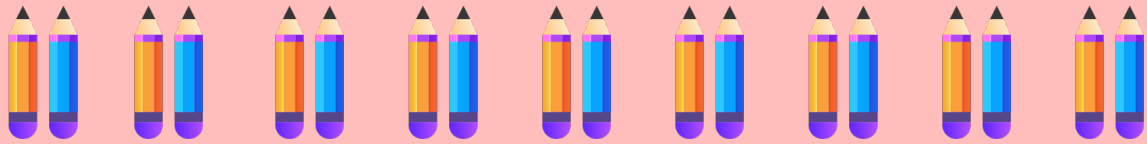

_____ pencils

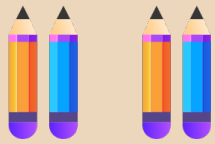

_____ pencils

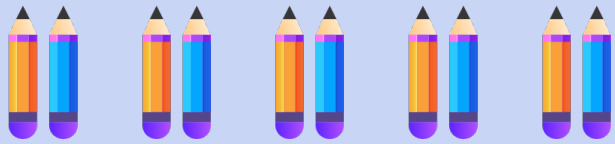

_____ pencils

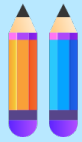

_____ pencils

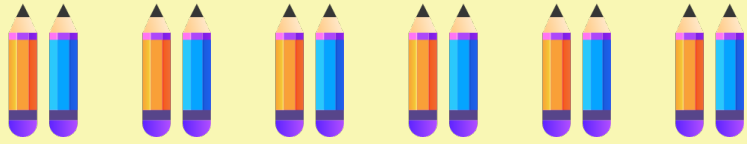

_____ pencils

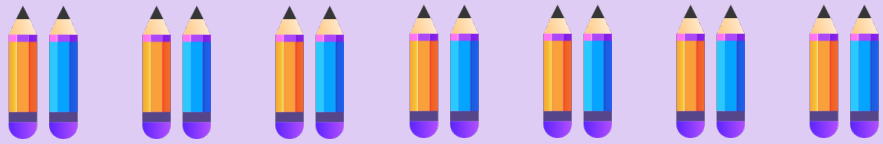

_____ pencils

Download the Curriculum-based **INFIQ** Digital Workbook from the App Store for **UNLIMITED QUESTIONS**

www.infiq.education
INFINITE QUIZZES

Counting & Number Patterns - Skip Count By 2s

Name _____ Date _____

Count by 2s and write how many penguins are there in all?

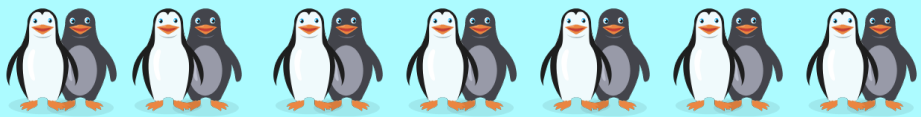

penguins

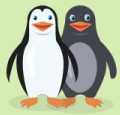

penguins

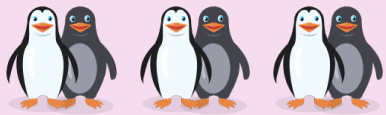

penguins

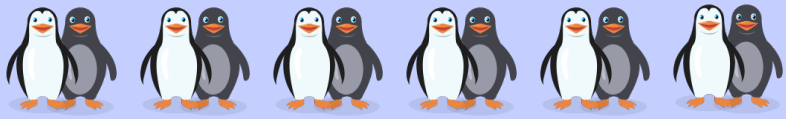

penguins

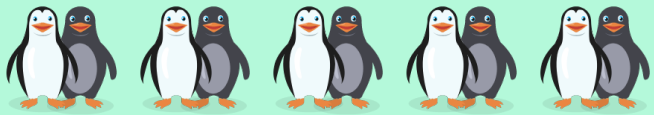

penguins

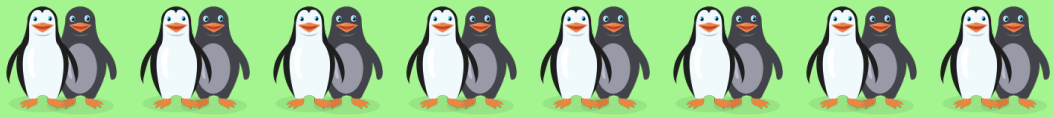

penguins

Download the Curriculum-based **INFIQ** Digital Workbook from the App Store for **UNLIMITED QUESTIONS**

www.infiq.education
INFINITE QUIZZES